Year 1 Maths Activity Mat: Autumn 1

Section 1

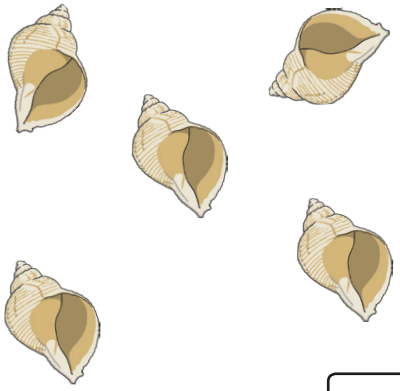

Take 2 away.

How many are left?

Section 2

Use a ruler to draw a square.

Section 3

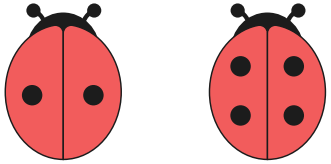

Tick the ladybird with the most spots.

Section 4

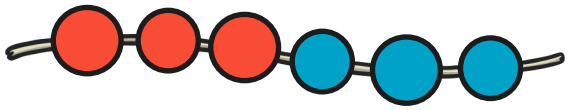

6 = ☐ + ☐

Section 5

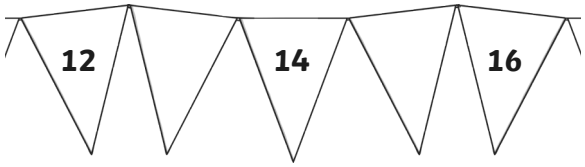

Write the 2 missing numbers on the flags.

Section 6

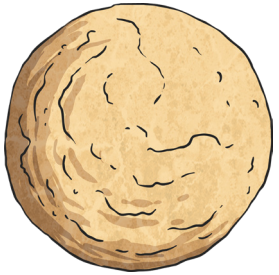

Draw the correct number of chocolate chips on the biscuit.

6

Section 7

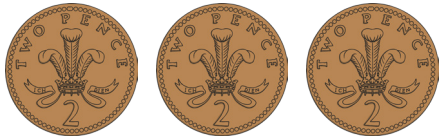

How much money is here?

Section 8

Kashim had:

1 dog

1 cat

2 fish

How many pets did he have?

Section 1

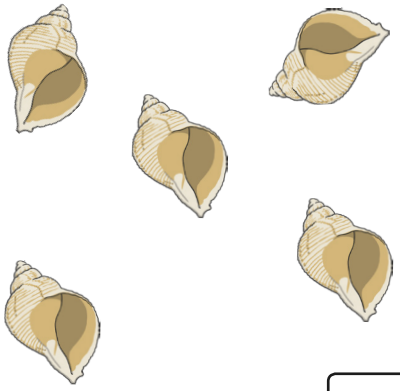

Take 2 away.

How many are left?

3

Section 2

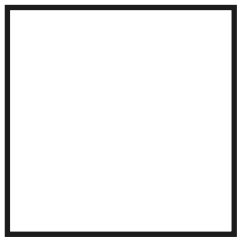

Use a ruler to draw a square.

Section 3

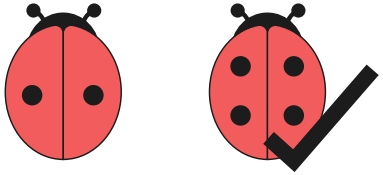

Tick the ladybird with the most spots.

Section 4

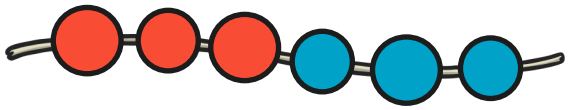

6 = 3 + 3

Section 5

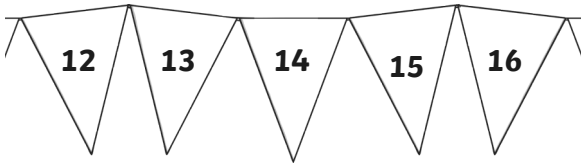

Write the 2 missing numbers on the flags.

Section 6

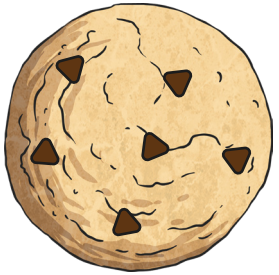

Draw the correct number of chocolate chips on the biscuit.

6

Section 7

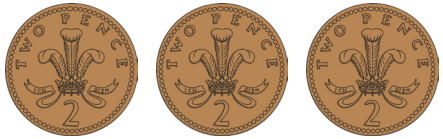

How much money is here?

6p

Section 8

Kashim has:

1 dog

1 cat

2 fish

How many pets does he have?

4

Year 1 Maths Activity Mat: Autumn 1

Section 1

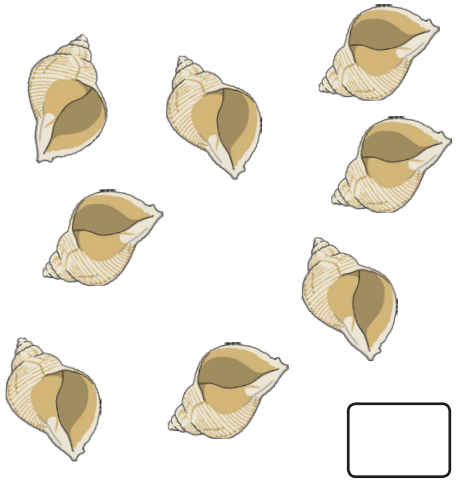

Take 2 away.

How many are left?

Section 2

Use a ruler to draw a rectangle.

Section 3

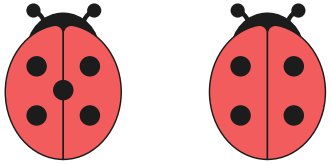

Tick the ladybird with the most spots.

Section 4

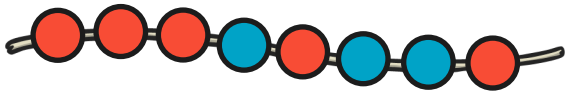

8 = ☐ + ☐

Section 5

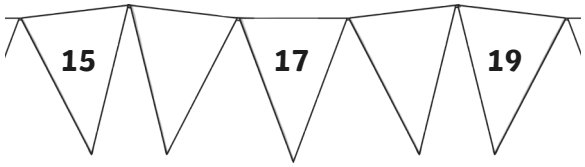

Write the 2 missing numbers on the flags.

Section 6

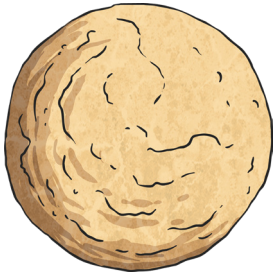

Draw the correct number of chocolate chips on the biscuit.

9

Section 7

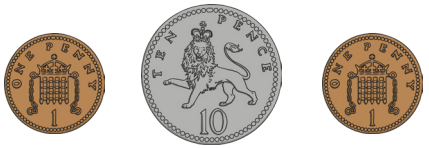

How much money is here?

Section 8

Molly has:

2 rabbits

2 cats

2 fish

How many pets does she have?

Section 1

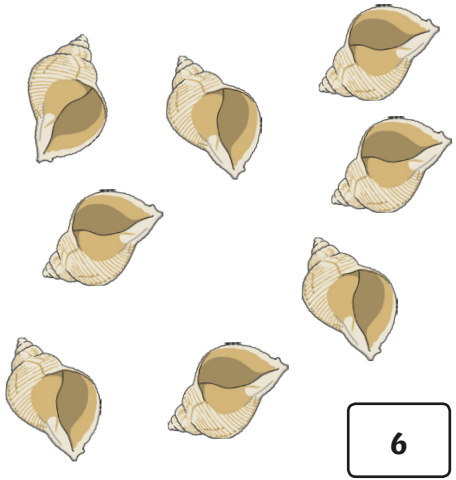

Take 2 away.

How many are left?

6

Section 2

Use a ruler to draw a rectangle.

Section 3

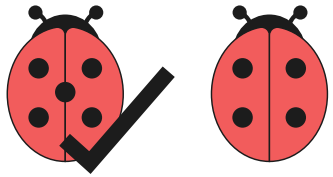

Tick the ladybird with the most spots.

Section 4

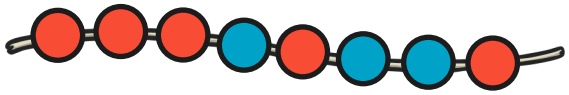

8 = 5 + 3

Section 5

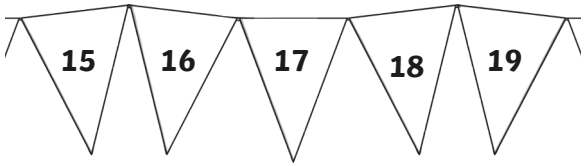

Write the 2 missing numbers on the flags.

Section 6

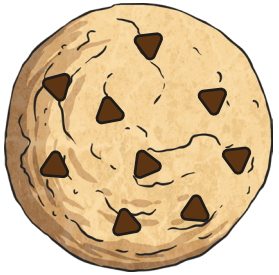

Draw the correct number of chocolate chips on the biscuit.

9

Section 7

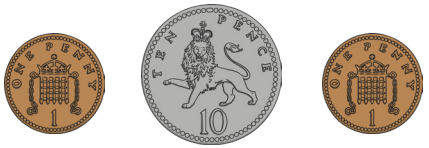

How much money is here?

12p

Section 8

Molly has:

2 rabbits

2 cats

2 fish

How many pets does she have?

6

Year 1 Maths Activity Mat: Autumn 1

Section 1

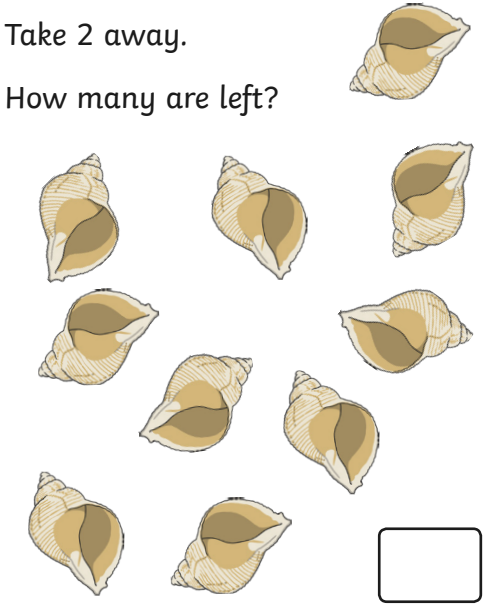

Take 2 away.

How many are left?

Section 2

Use a ruler to draw a triangle.

Section 3

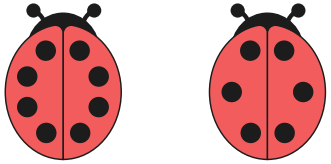

Tick the ladybird with the most spots.

Section 4

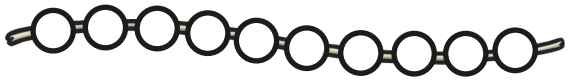

Use one colour to colour some of the beads.
Write a number statement to match.

10 = ☐ + ☐

Section 5

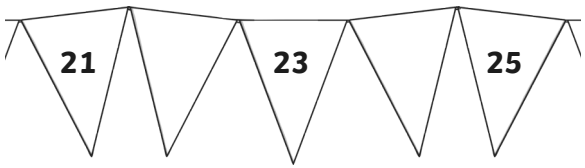

Write the 2 missing numbers on the flags.

Section 6

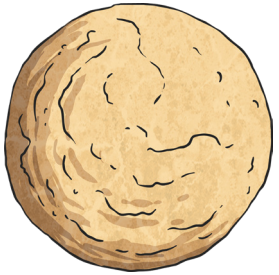

Draw the correct number of chocolate chips on the biscuit.

12

Section 7

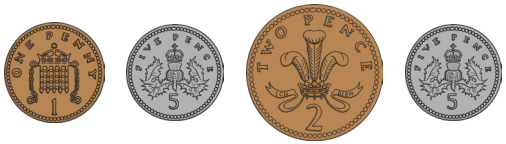

How much money is here?

Section 8

Eva has:

2 dogs

1 cat

4 fish

How many pets does she have?

Section 1

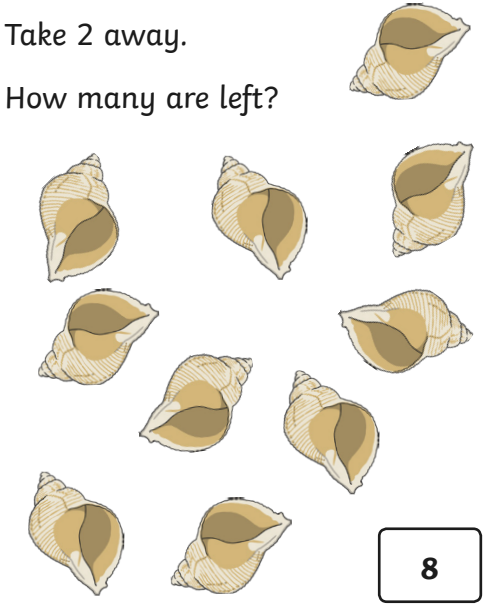

Take 2 away.

How many are left?

8

Section 2

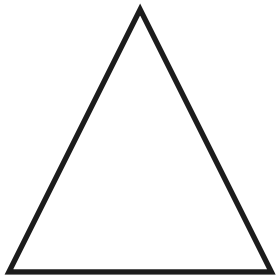

Use a ruler to draw a triangle.

Section 3

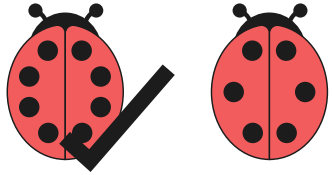

Tick the ladybird with the most spots.

Section 4

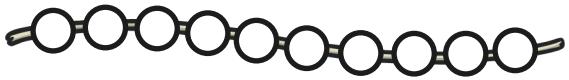

Use one colour to colour some of the beads.
Write a number statement to match.

Beads and number statement that correctly shows any number bond that equals 10.

Section 5

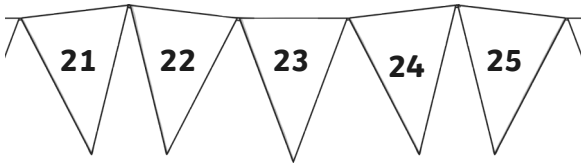

Write the 2 missing numbers on the flags.

Section 6

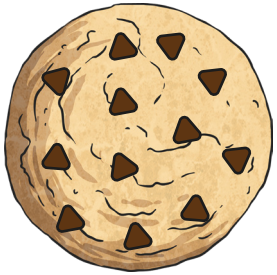

Draw the correct number of chocolate chips on the biscuit.

12

Section 7

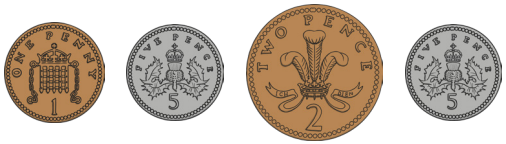

How much money is here?

13p

Section 8

Eva has:
2 dogs
1 cat
4 fish
How many pets does she have?

7